ERKEN ÖĞRENME

48+

6. hafta 3. gün

tudem yanında

- Görsel Algı ve Dikkat
- Çizgi Çalışmaları
- Matematik

Ücretsizdir.

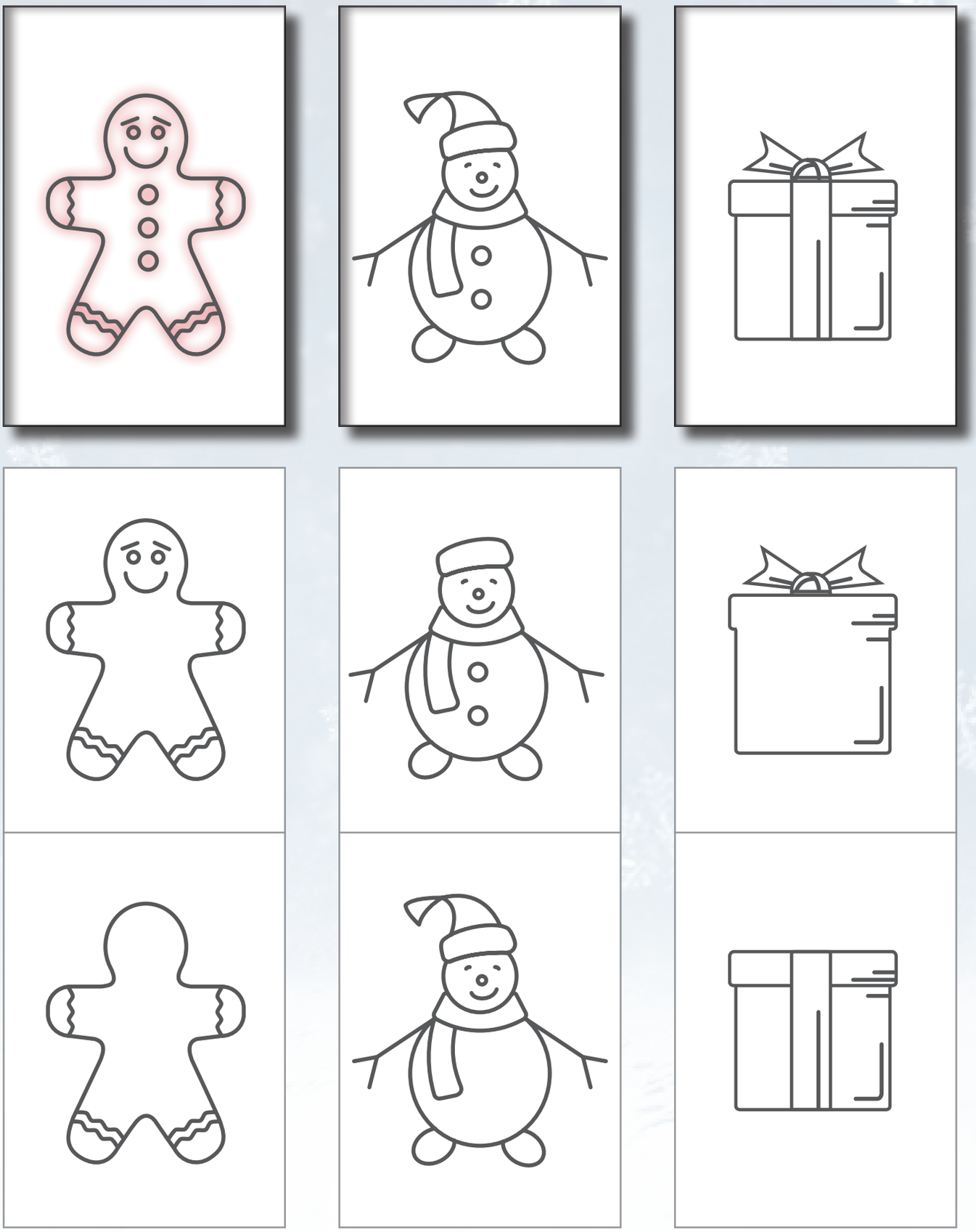

• Sütunlardaki resimlerde eksik bırakılan yerleri çizerek tamamla.

tudem yanında

• Parti

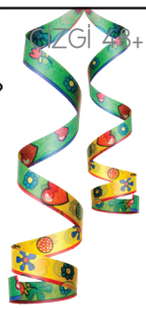

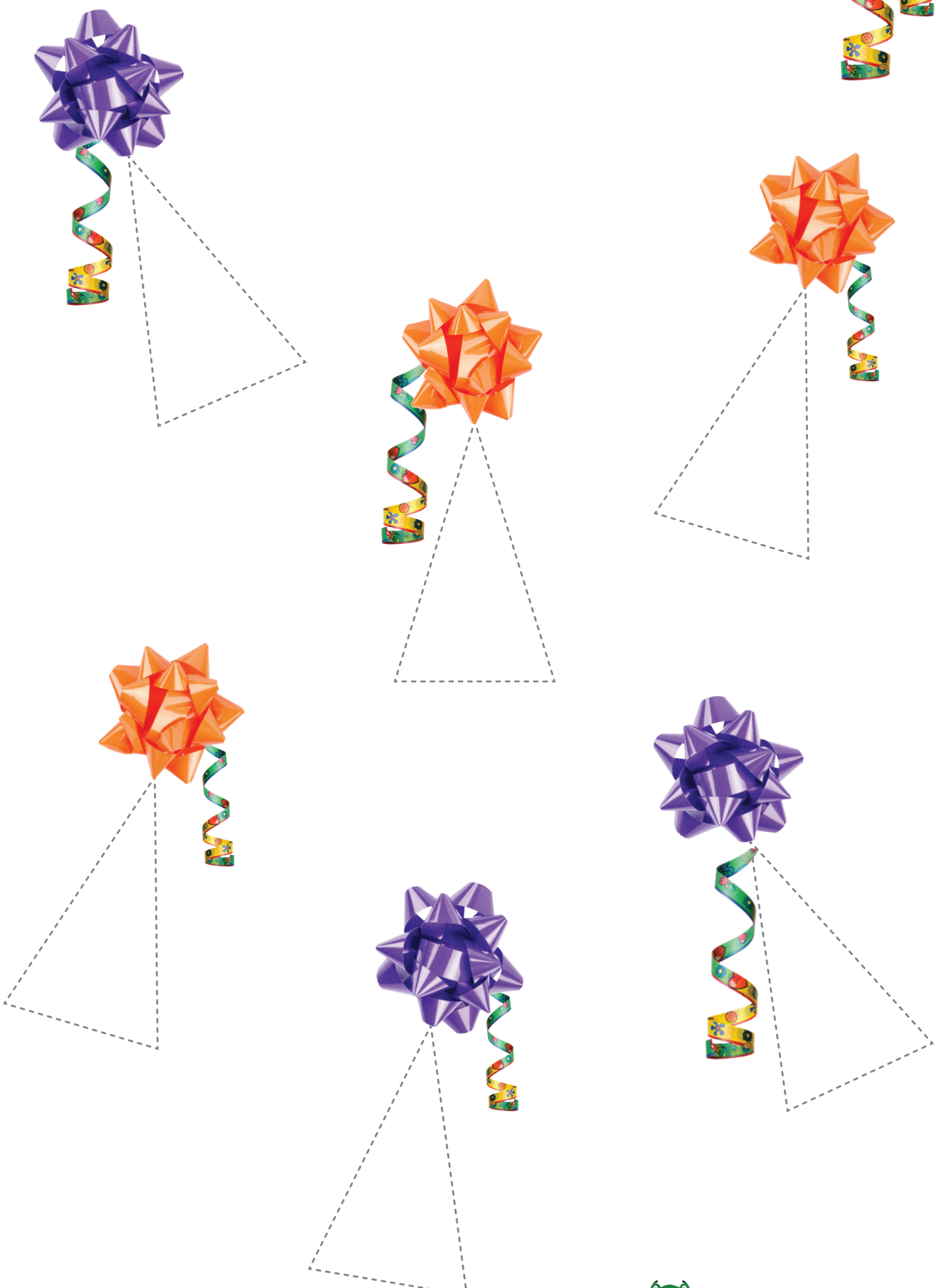

şapkalarının çizgilerini tamamla ve üstüne istediğin desenleri çiz.

tudem yanında

Tahmin

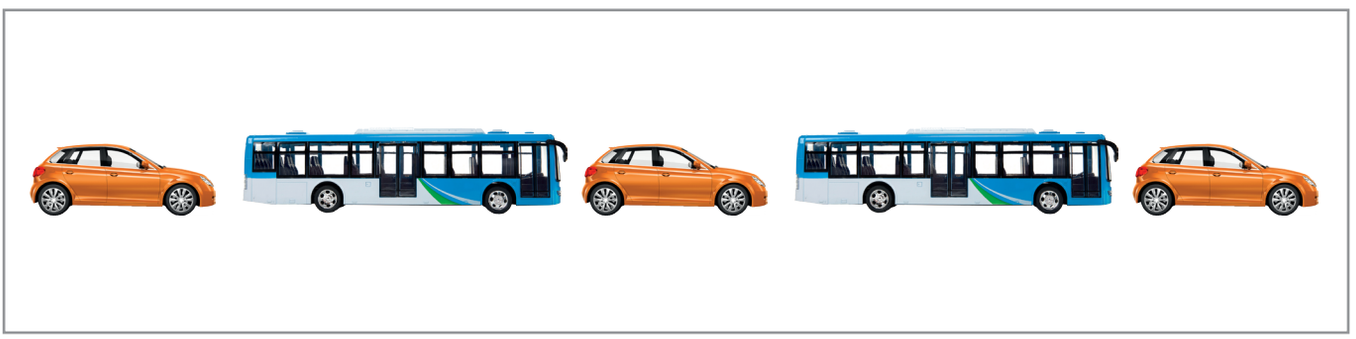

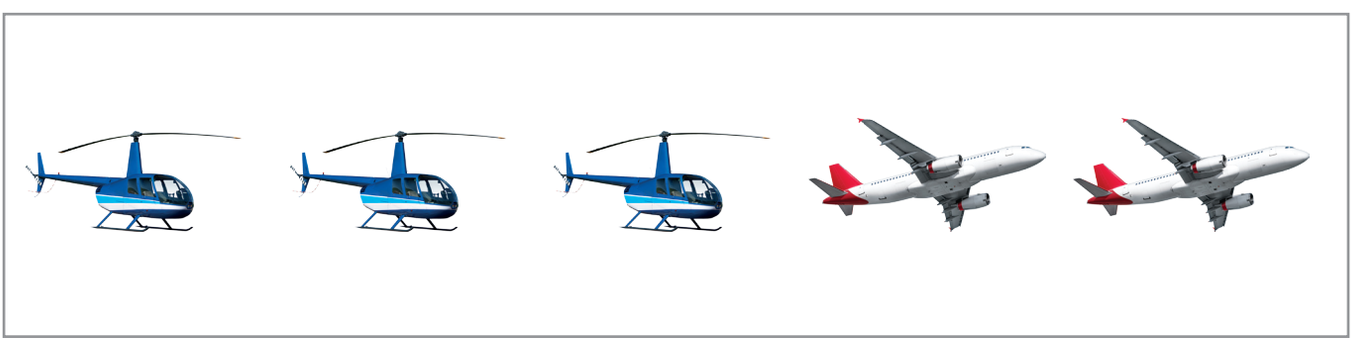

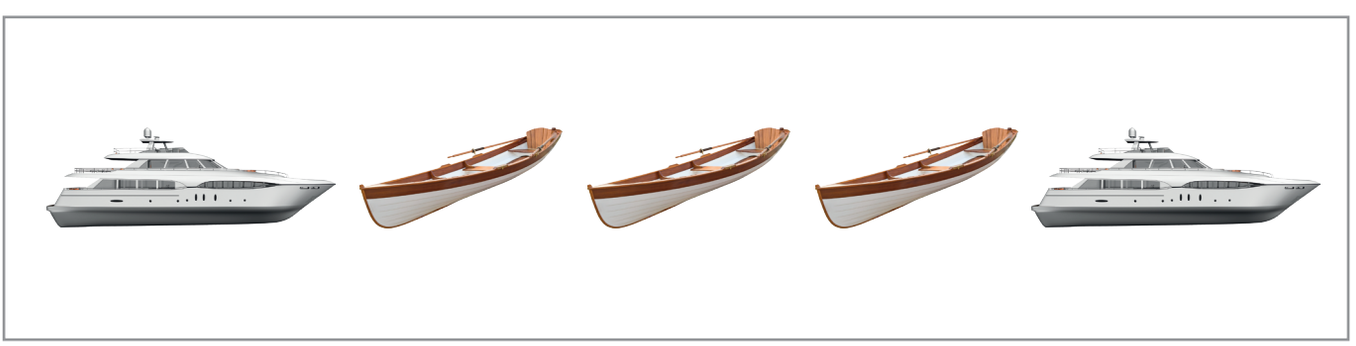

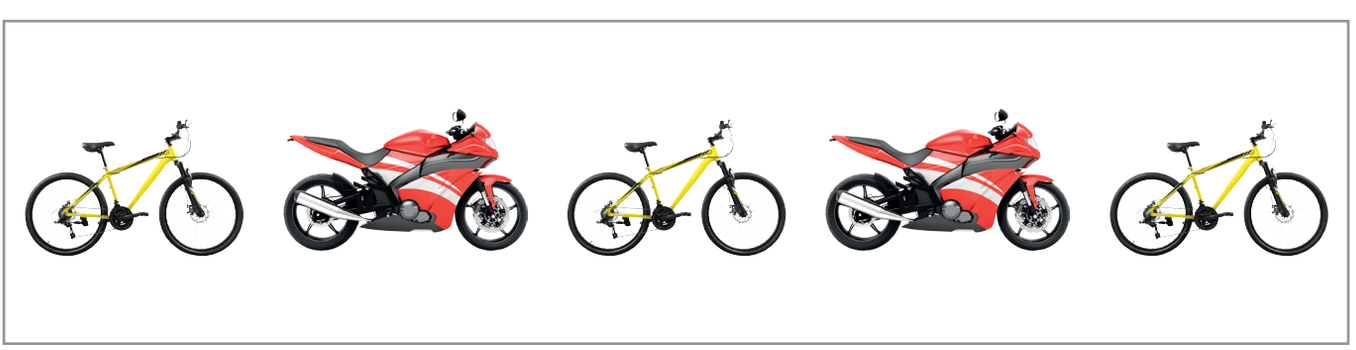

- Taşıtları incele.
- Her sırada 2 farklı taşıt var. Hangisi daha fazla tahmin et.
- Daha f azla olanları daire (O) içine al.