ERKEN ÖĞRENME

48+

7. hafta 2. gün

tudem yanında

- Görsel Algı ve Dikkat
- Çizgi Çalışmaları
- Matematik

Ücretsizdir.

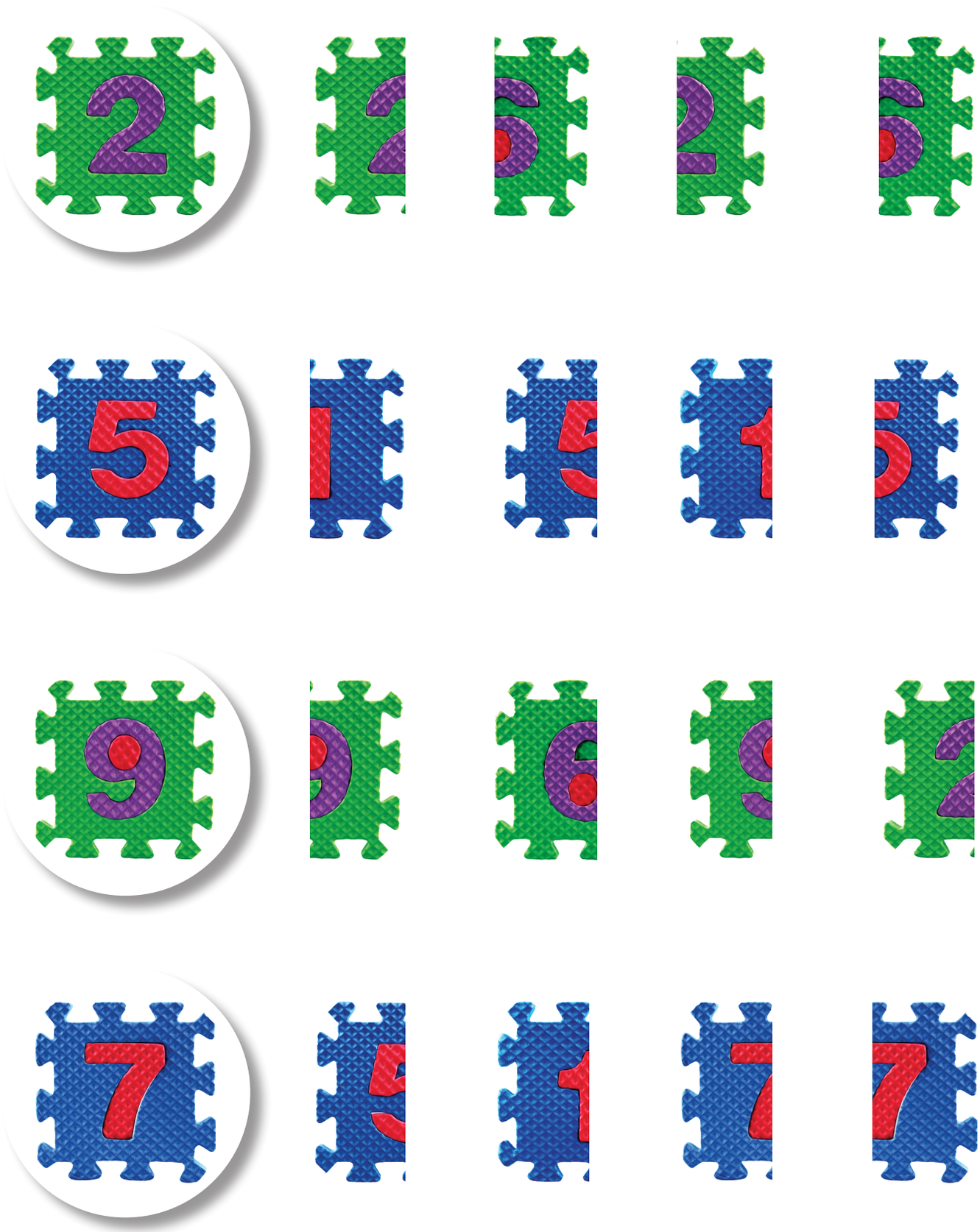

- Her sırada baştaki rakamı oluşturan parçaları bul.
- Daire (O) içine al.

tudem yanında

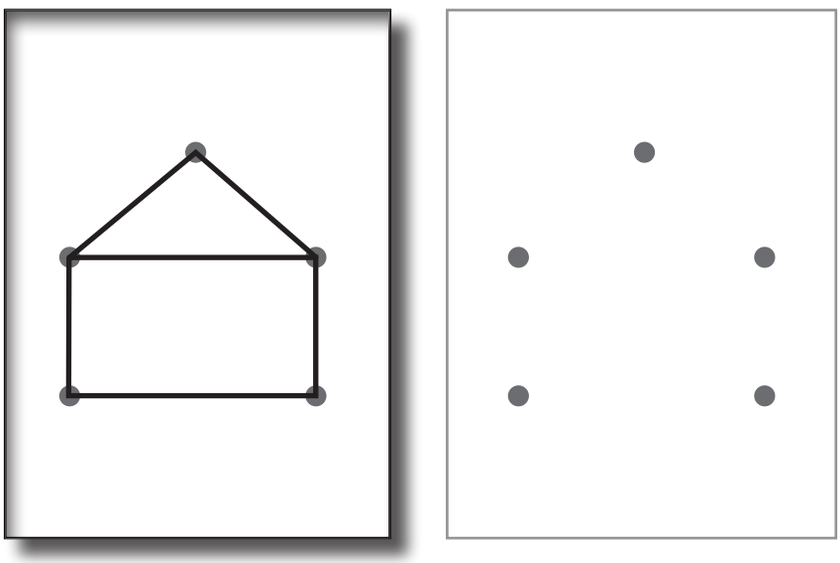

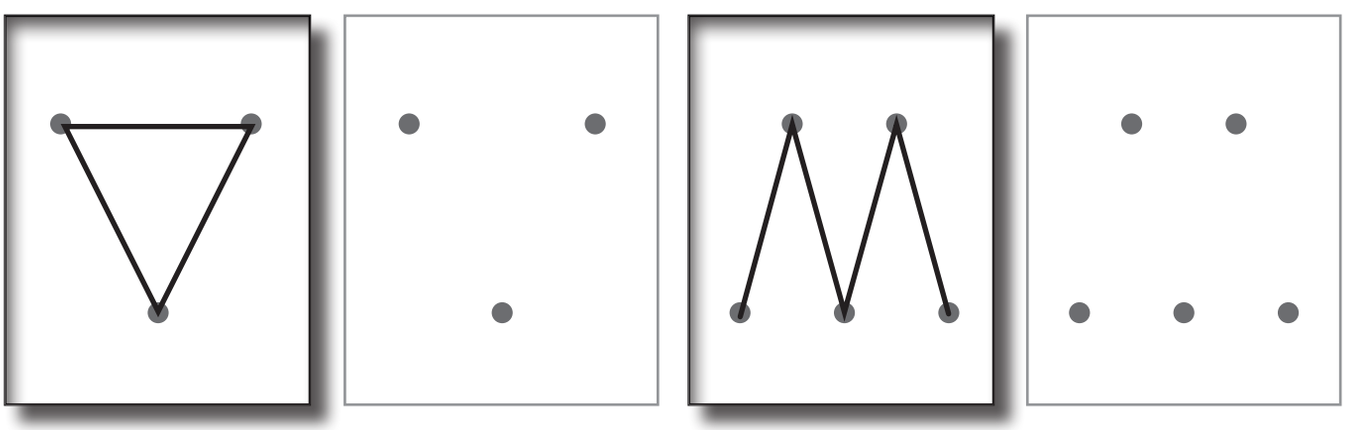

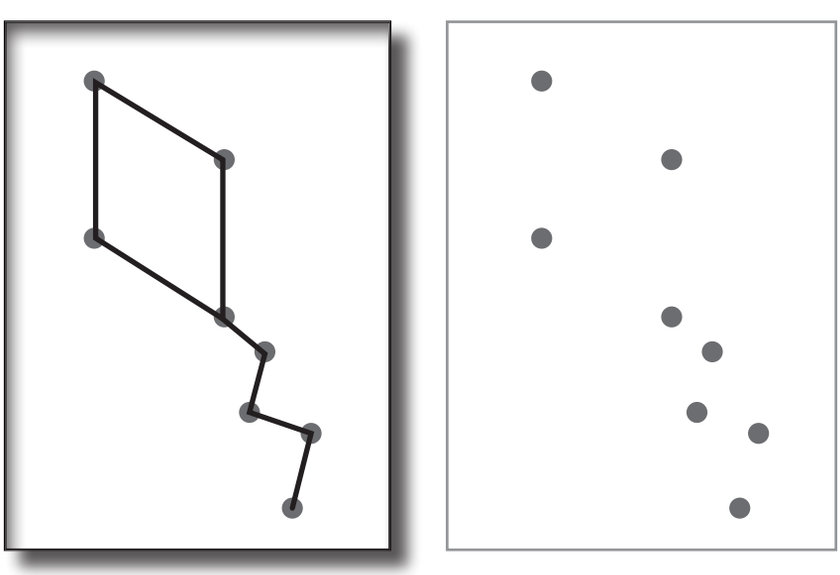

- Baştaki kutuları incele.
- Karelerin içindeki noktaları örnekteki gibi birleştirerek tamamla.

tudem yanında

Örüntü

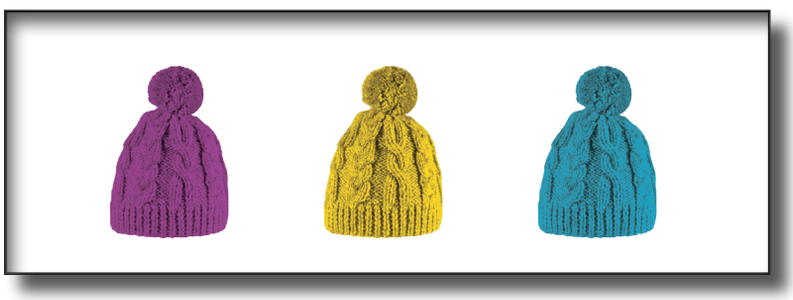

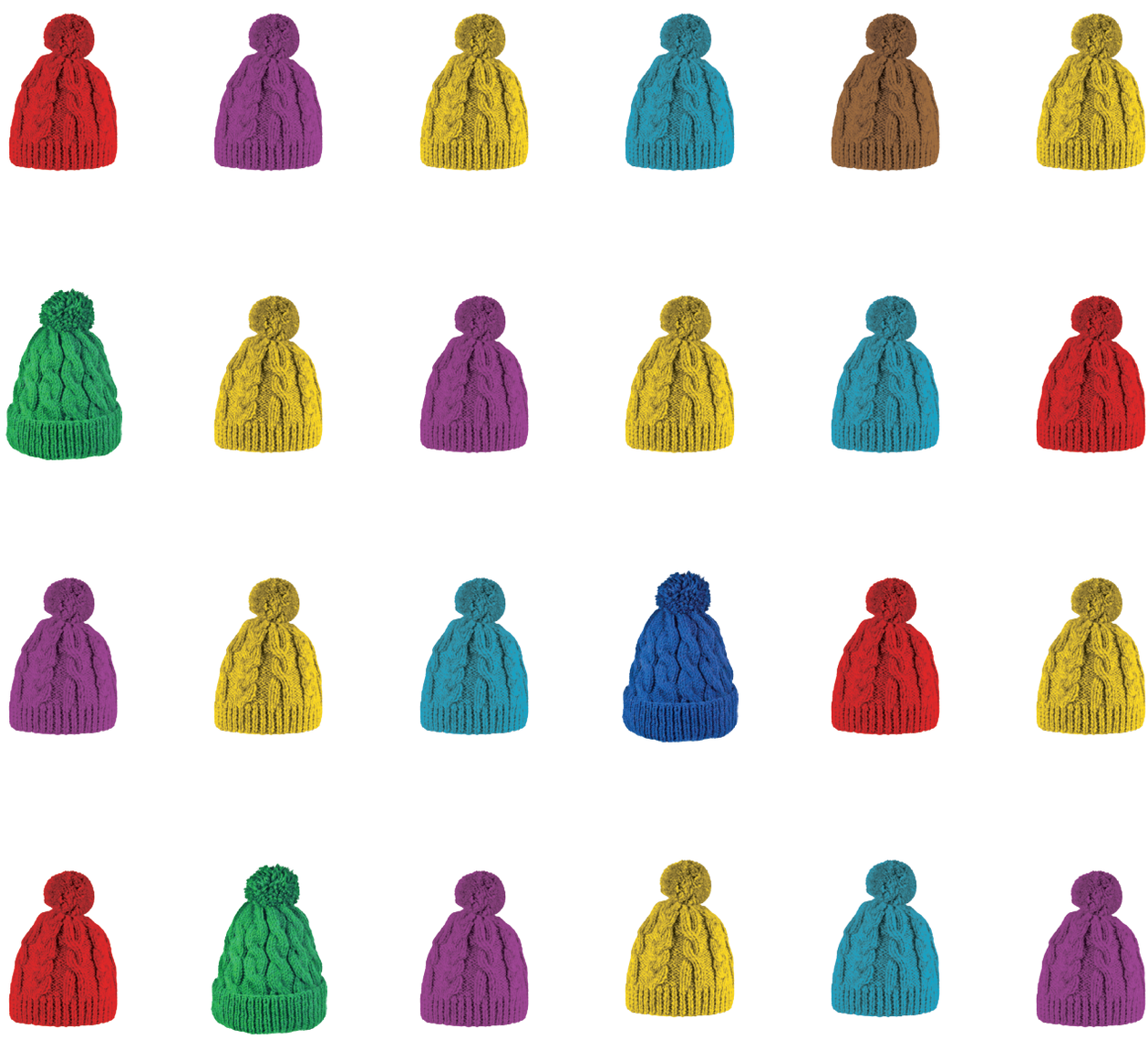

- Dikdörtgen içindeki bere örüntüsünü incele.
- Her sırada 3'lü örüntüyü bul.
- Dikdörtgen (▭) çerçeve içine al.

tudem yanında